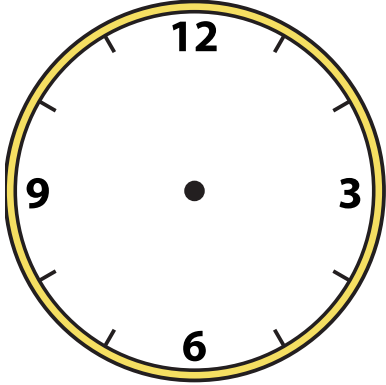





Draw the hour and minute hand on the clock so it represents the time shown.

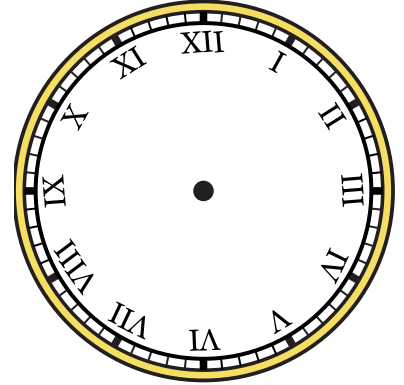
1) 2:40



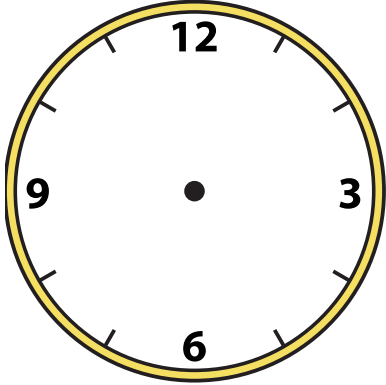
2) 10:00




3) 10:50



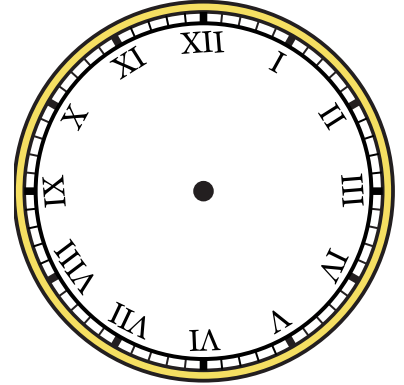
4) 2:05



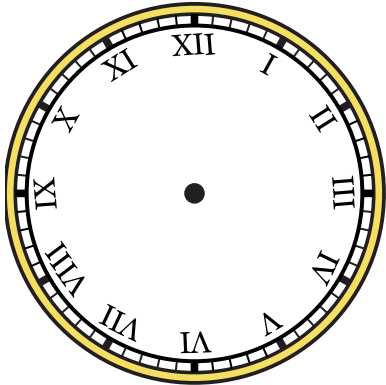
5) 4:10




6) 2:15



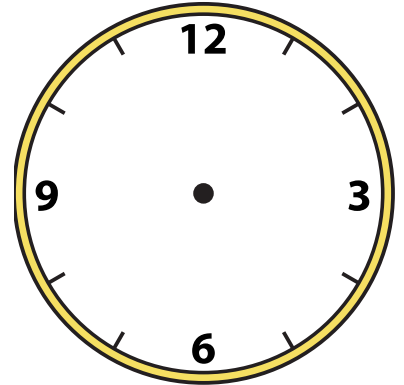
7) 3:35



8) 2:00




9) 7:40






Draw the hour and minute hand on the clock so it represents the time shown.


1) 2:40




2) 10:00




3) 10:50




4) 2:05




5) 4:10




6) 2:15



7) 3:35



8) 2:00



9) 7:40

