Determining Change

Name:

Find the change for each receipt.

1)

Olivia's Office Supplies	
Box of pens	$3.88
Pack of pencils	$2.62
Paper	$1.23

If you paid with a 20 dollar bill, how much change would you receive?

2)

Clothing Store	
Shoes	$2.11
Shirt	$4.92
Socks	$3.65

If you paid with a 20 dollar bill, how much change would you receive?

3)

Restaurant Supplies	
Spoons	$3.61
Forks	$2.02
Plates	$4.92

If you paid with a 20 dollar bill, how much change would you receive?

4)

Lumber Store	
Nails	$3.60
Board	$3.80
Screws	$3.02
Pencils	$1.77

If you paid with a 20 dollar bill, how much change would you receive?

5)

Organic Fruits	
Apples	$1.39
Oranges	$4.76
Pears	$3.14
Cherries	$1.22
Peaches	$1.08

If you paid with a 20 dollar bill, how much change would you receive?

6)

Movie Theater	
Popcorn	$1.09
Soda	$3.57
Candy	$3.38
Nachos	$3.09

If you paid with a 20 dollar bill, how much change would you receive?

Answers

1. _____
2. _____
3. _____
4. _____
5. _____
6. _____

1-6	83	67	50	33	17	0

Determining Change

Name: **Answer Key**

Find the change for each receipt.

1)

Olivia's Office Supplies	
Box of pens	$3.88
Pack of pencils	$2.62
Paper	$1.23
	Total: $7.73

If you paid with a 20 dollar bill, how much change would you receive?

2)

Clothing Store	
Shoes	$2.11
Shirt	$4.92
Socks	$3.65
	Total: $10.68

If you paid with a 20 dollar bill, how much change would you receive?

3)

Restaurant Supplies	
Spoons	$3.61
Forks	$2.02
Plates	$4.92
	Total: $10.55

If you paid with a 20 dollar bill, how much change would you receive?

4)

Lumber Store	
Nails	$3.60
Board	$3.80
Screws	$3.02
Pencils	$1.77
	Total: $12.19

If you paid with a 20 dollar bill, how much change would you receive?

5)

Organic Fruits	
Apples	$1.39
Oranges	$4.76
Pears	$3.14
Cherries	$1.22
Peaches	$1.08
	Total: $11.59

If you paid with a 20 dollar bill, how much change would you receive?

6)

Movie Theater	
Popcorn	$1.09
Soda	$3.57
Candy	$3.38
Nachos	$3.09
	Total: $11.13

If you paid with a 20 dollar bill, how much change would you receive?

Answers

1. **$12.27**
2. **$9.32**
3. **$9.45**
4. **$7.81**
5. **$8.41**
6. **$8.87**

1-6	83	67	50	33	17	0

Determining Change

Name:

Find the change for each receipt.

1)

Olivia's Office Supplies	
Box of pens	$3.79
Pack of pencils	$2.70
Paper	$3.04
Fasteners	$4.37
Folders	$4.85

If you paid with a 20 dollar bill, how much change would you receive?

2)

Restaurant Supplies	
Spoons	$2.74
Forks	$4.90
Plates	$4.73
Cups	$1.40
Napkins	$4.43

If you paid with a 20 dollar bill, how much change would you receive?

3)

Movie Theater	
Popcorn	$1.38
Soda	$2.70
Candy	$3.24
Nachos	$1.41

If you paid with a 20 dollar bill, how much change would you receive?

4)

John's Groceries	
Eggs	$4.42
Milk	$4.38
Cheese	$3.82
Bread	$1.82
Meat	$3.21

If you paid with a 20 dollar bill, how much change would you receive?

5)

Sports Store	
Baseball	$1.69
Baseball Cap	$1.65
Knee Pad	$3.20
Gloves	$2.97

If you paid with a 20 dollar bill, how much change would you receive?

6)

Clothing Store	
Shoes	$4.80
Shirt	$1.53
Socks	$4.32
Hat	$1.06

If you paid with a 20 dollar bill, how much change would you receive?

Answers

1. _____
2. _____
3. _____
4. _____
5. _____
6. _____

1-6	83	67	50	33	17	0

Determining Change

Name: **Answer Key**

Find the change for each receipt.

1)

Olivia's Office Supplies	
Box of pens	$3.79
Pack of pencils	$2.70
Paper	$3.04
Fasteners	$4.37
Folders	$4.85
	Total: $18.75

If you paid with a 20 dollar bill, how much change would you receive?

2)

Restaurant Supplies	
Spoons	$2.74
Forks	$4.90
Plates	$4.73
Cups	$1.40
Napkins	$4.43
	Total: $18.20

If you paid with a 20 dollar bill, how much change would you receive?

3)

Movie Theater	
Popcorn	$1.38
Soda	$2.70
Candy	$3.24
Nachos	$1.41
	Total: $8.73

If you paid with a 20 dollar bill, how much change would you receive?

4)

John's Groceries	
Eggs	$4.42
Milk	$4.38
Cheese	$3.82
Bread	$1.82
Meat	$3.21
	Total: $17.65

If you paid with a 20 dollar bill, how much change would you receive?

5)

Sports Store	
Baseball	$1.69
Baseball Cap	$1.65
Knee Pad	$3.20
Gloves	$2.97
	Total: $9.51

If you paid with a 20 dollar bill, how much change would you receive?

6)

Clothing Store	
Shoes	$4.80
Shirt	$1.53
Socks	$4.32
Hat	$1.06
	Total: $11.71

If you paid with a 20 dollar bill, how much change would you receive?

Answers

1. **$1.25**
2. **$1.80**
3. **$11.27**
4. **$2.35**
5. **$10.49**
6. **$8.29**

1-6	83	67	50	33	17	0

Determining Change

Name:

Find the change for each receipt.

1)

Lumber Store	
Nails	$4.62
Board	$3.79
Screws	$3.68

If you paid with a 20 dollar bill, how much change would you receive?

2)

John's Groceries	
Eggs	$2.44
Milk	$1.88
Cheese	$1.61
Bread	$2.44

If you paid with a 20 dollar bill, how much change would you receive?

3)

Clothing Store	
Shoes	$3.82
Shirt	$3.73
Socks	$1.16

If you paid with a 20 dollar bill, how much change would you receive?

4)

Olivia's Office Supplies	
Box of pens	$1.05
Pack of pencils	$2.24
Paper	$2.40
Fasteners	$1.36

If you paid with a 20 dollar bill, how much change would you receive?

5)

Movie Theater	
Popcorn	$3.19
Soda	$4.24
Candy	$1.19

If you paid with a 20 dollar bill, how much change would you receive?

6)

Sports Store	
Baseball	$1.10
Baseball Cap	$2.85
Knee Pad	$2.52
Gloves	$1.97
Glasses	$3.55

If you paid with a 20 dollar bill, how much change would you receive?

Answers

1. _____
2. _____
3. _____
4. _____
5. _____
6. _____

1-6	83	67	50	33	17	0

Determining Change

Name: **Answer Key**

Find the change for each receipt.

1)

Lumber Store	
Nails	$4.62
Board	$3.79
Screws	$3.68
	Total: $12.09

If you paid with a 20 dollar bill, how much change would you receive?

2)

John's Groceries	
Eggs	$2.44
Milk	$1.88
Cheese	$1.61
Bread	$2.44
	Total: $8.37

If you paid with a 20 dollar bill, how much change would you receive?

3)

Clothing Store	
Shoes	$3.82
Shirt	$3.73
Socks	$1.16
	Total: $8.71

If you paid with a 20 dollar bill, how much change would you receive?

4)

Olivia's Office Supplies	
Box of pens	$1.05
Pack of pencils	$2.24
Paper	$2.40
Fasteners	$1.36
	Total: $7.05

If you paid with a 20 dollar bill, how much change would you receive?

5)

Movie Theater	
Popcorn	$3.19
Soda	$4.24
Candy	$1.19
	Total: $8.62

If you paid with a 20 dollar bill, how much change would you receive?

6)

Sports Store	
Baseball	$1.10
Baseball Cap	$2.85
Knee Pad	$2.52
Gloves	$1.97
Glasses	$3.55
	Total: $11.99

If you paid with a 20 dollar bill, how much change would you receive?

Answers

1. **$7.91**
2. **$11.63**
3. **$11.29**
4. **$12.95**
5. **$11.38**
6. **$8.01**

1-6	83	67	50	33	17	0

Determining Change

Name:

Find the change for each receipt.

1)

Movie Theater	
Popcorn	$1.15
Soda	$3.83
Candy	$3.70

If you paid with a 20 dollar bill, how much change would you receive?

2)

Olivia's Office Supplies	
Box of pens	$2.18
Pack of pencils	$1.91
Paper	$3.04

If you paid with a 20 dollar bill, how much change would you receive?

3)

Lumber Store	
Nails	$3.05
Board	$3.49
Screws	$4.62
Pencils	$2.15

If you paid with a 20 dollar bill, how much change would you receive?

4)

Clothing Store	
Shoes	$4.36
Shirt	$3.34
Socks	$3.48

If you paid with a 20 dollar bill, how much change would you receive?

5)

Sports Store	
Baseball	$1.34
Baseball Cap	$2.70
Knee Pad	$3.32
Gloves	$1.21

If you paid with a 20 dollar bill, how much change would you receive?

6)

Candy Shop	
Lollipops	$1.53
Chocolate	$4.40
Gummies	$2.66
Caramel	$2.99
Hard Candy	$2.11

If you paid with a 20 dollar bill, how much change would you receive?

Answers

1. _____
2. _____
3. _____
4. _____
5. _____
6. _____

1-6	83	67	50	33	17	0

Determining Change

Name: **Answer Key**

Find the change for each receipt.

1)

Movie Theater	
Popcorn	$1.15
Soda	$3.83
Candy	$3.70
	Total: $8.68

If you paid with a 20 dollar bill, how much change would you receive?

2)

Olivia's Office Supplies	
Box of pens	$2.18
Pack of pencils	$1.91
Paper	$3.04
	Total: $7.13

If you paid with a 20 dollar bill, how much change would you receive?

3)

Lumber Store	
Nails	$3.05
Board	$3.49
Screws	$4.62
Pencils	$2.15
	Total: $13.31

If you paid with a 20 dollar bill, how much change would you receive?

4)

Clothing Store	
Shoes	$4.36
Shirt	$3.34
Socks	$3.48
	Total: $11.18

If you paid with a 20 dollar bill, how much change would you receive?

5)

Sports Store	
Baseball	$1.34
Baseball Cap	$2.70
Knee Pad	$3.32
Gloves	$1.21
	Total: $8.57

If you paid with a 20 dollar bill, how much change would you receive?

6)

Candy Shop	
Lollipops	$1.53
Chocolate	$4.40
Gummies	$2.66
Caramel	$2.99
Hard Candy	$2.11
	Total: $13.69

If you paid with a 20 dollar bill, how much change would you receive?

Answers

1. **$11.32**
2. **$12.87**
3. **$6.69**
4. **$8.82**
5. **$11.43**
6. **$6.31**

1-6	83	67	50	33	17	0

Determining Change

Name:

Find the change for each receipt.

1)

Organic Fruits	
Apples	$1.77
Oranges	$2.51
Pears	$2.66
Cherries	$3.23
Peaches	$4.72

If you paid with a 20 dollar bill, how much change would you receive?

2)

Sports Store	
Baseball	$1.28
Baseball Cap	$2.40
Knee Pad	$3.88
Gloves	$2.71
Glasses	$1.46

If you paid with a 20 dollar bill, how much change would you receive?

3)

John's Groceries	
Eggs	$2.80
Milk	$2.23
Cheese	$4.41
Bread	$1.70

If you paid with a 20 dollar bill, how much change would you receive?

4)

Movie Theater	
Popcorn	$1.97
Soda	$3.46
Candy	$4.97
Nachos	$4.04

If you paid with a 20 dollar bill, how much change would you receive?

5)

Olivia's Office Supplies	
Box of pens	$1.25
Pack of pencils	$2.97
Paper	$2.35
Fasteners	$4.75

If you paid with a 20 dollar bill, how much change would you receive?

6)

Lumber Store	
Nails	$2.52
Board	$4.33
Screws	$2.92
Pencils	$2.85
Ear Plugs	$4.72

If you paid with a 20 dollar bill, how much change would you receive?

Answers

1. _____
2. _____
3. _____
4. _____
5. _____
6. _____

1-6	83	67	50	33	17	0

Determining Change

Name: **Answer Key**

Find the change for each receipt.

1)

Organic Fruits	
Apples	$1.77
Oranges	$2.51
Pears	$2.66
Cherries	$3.23
Peaches	$4.72
	Total: $14.89

If you paid with a 20 dollar bill, how much change would you receive?

2)

Sports Store	
Baseball	$1.28
Baseball Cap	$2.40
Knee Pad	$3.88
Gloves	$2.71
Glasses	$1.46
	Total: $11.73

If you paid with a 20 dollar bill, how much change would you receive?

3)

John's Groceries	
Eggs	$2.80
Milk	$2.23
Cheese	$4.41
Bread	$1.70
	Total: $11.14

If you paid with a 20 dollar bill, how much change would you receive?

4)

Movie Theater	
Popcorn	$1.97
Soda	$3.46
Candy	$4.97
Nachos	$4.04
	Total: $14.44

If you paid with a 20 dollar bill, how much change would you receive?

5)

Olivia's Office Supplies	
Box of pens	$1.25
Pack of pencils	$2.97
Paper	$2.35
Fasteners	$4.75
	Total: $11.32

If you paid with a 20 dollar bill, how much change would you receive?

6)

Lumber Store	
Nails	$2.52
Board	$4.33
Screws	$2.92
Pencils	$2.85
Ear Plugs	$4.72
	Total: $17.34

If you paid with a 20 dollar bill, how much change would you receive?

Answers

1. **$5.11**
2. **$8.27**
3. **$8.86**
4. **$5.56**
5. **$8.68**
6. **$2.66**

1-6	83	67	50	33	17	0

Determining Change

Name:

Find the change for each receipt.

1)

Olivia's Office Supplies	
Box of pens	$1.79
Pack of pencils	$1.38
Paper	$4.67
Fasteners	$4.16

If you paid with a 20 dollar bill, how much change would you receive?

2)

Clothing Store	
Shoes	$2.93
Shirt	$3.34
Socks	$2.41
Hat	$4.82
Pants	$1.64

If you paid with a 20 dollar bill, how much change would you receive?

3)

Malt Shop	
Hot Dog	$2.33
Burger	$3.92
Soda	$4.54
Shake	$2.88
Malt	$1.22

If you paid with a 20 dollar bill, how much change would you receive?

4)

Sports Store	
Baseball	$3.36
Baseball Cap	$2.24
Knee Pad	$1.04
Gloves	$2.62

If you paid with a 20 dollar bill, how much change would you receive?

5)

Candy Shop	
Lollipops	$3.72
Chocolate	$3.52
Gummies	$4.14
Caramel	$1.62
Hard Candy	$1.40

If you paid with a 20 dollar bill, how much change would you receive?

6)

John's Groceries	
Eggs	$1.24
Milk	$4.63
Cheese	$4.79

If you paid with a 20 dollar bill, how much change would you receive?

Answers

1. _____
2. _____
3. _____
4. _____
5. _____
6. _____

1-6	83	67	50	33	17	0

Determining Change

Name: **Answer Key**

Find the change for each receipt.

1)

Olivia's Office Supplies	
Box of pens	$1.79
Pack of pencils	$1.38
Paper	$4.67
Fasteners	$4.16
	Total: $12.00

If you paid with a 20 dollar bill, how much change would you receive?

2)

Clothing Store	
Shoes	$2.93
Shirt	$3.34
Socks	$2.41
Hat	$4.82
Pants	$1.64
	Total: $15.14

If you paid with a 20 dollar bill, how much change would you receive?

3)

Malt Shop	
Hot Dog	$2.33
Burger	$3.92
Soda	$4.54
Shake	$2.88
Malt	$1.22
	Total: $14.89

If you paid with a 20 dollar bill, how much change would you receive?

4)

Sports Store	
Baseball	$3.36
Baseball Cap	$2.24
Knee Pad	$1.04
Gloves	$2.62
	Total: $9.26

If you paid with a 20 dollar bill, how much change would you receive?

5)

Candy Shop	
Lollipops	$3.72
Chocolate	$3.52
Gummies	$4.14
Caramel	$1.62
Hard Candy	$1.40
	Total: $14.40

If you paid with a 20 dollar bill, how much change would you receive?

6)

John's Groceries	
Eggs	$1.24
Milk	$4.63
Cheese	$4.79
	Total: $10.66

If you paid with a 20 dollar bill, how much change would you receive?

Answers

1. **$8.00**
2. **$4.86**
3. **$5.11**
4. **$10.74**
5. **$5.60**
6. **$9.34**

1-6	83	67	50	33	17	0

Determining Change

Name:

Find the change for each receipt.

1)

Clothing Store	
Shoes	$2.39
Shirt	$1.59
Socks	$4.80
Hat	$3.98

If you paid with a 20 dollar bill, how much change would you receive?

2)

Sports Store	
Baseball	$4.60
Baseball Cap	$1.69
Knee Pad	$3.18

If you paid with a 20 dollar bill, how much change would you receive?

3)

Lumber Store	
Nails	$4.05
Board	$1.51
Screws	$3.64
Pencils	$1.63
Ear Plugs	$4.49

If you paid with a 20 dollar bill, how much change would you receive?

4)

Restaurant Supplies	
Spoons	$1.69
Forks	$2.46
Plates	$4.97

If you paid with a 20 dollar bill, how much change would you receive?

5)

Malt Shop	
Hot Dog	$3.17
Burger	$3.49
Soda	$1.52
Shake	$4.95

If you paid with a 20 dollar bill, how much change would you receive?

6)

Organic Fruits	
Apples	$2.27
Oranges	$4.25
Pears	$1.01
Cherries	$3.61
Peaches	$1.81

If you paid with a 20 dollar bill, how much change would you receive?

Answers

1. _____
2. _____
3. _____
4. _____
5. _____
6. _____

1-6	83	67	50	33	17	0

Determining Change

Name: **Answer Key**

Find the change for each receipt.

1)

Clothing Store	
Shoes	$2.39
Shirt	$1.59
Socks	$4.80
Hat	$3.98
	Total: $12.76

If you paid with a 20 dollar bill, how much change would you receive?

2)

Sports Store	
Baseball	$4.60
Baseball Cap	$1.69
Knee Pad	$3.18
	Total: $9.47

If you paid with a 20 dollar bill, how much change would you receive?

3)

Lumber Store	
Nails	$4.05
Board	$1.51
Screws	$3.64
Pencils	$1.63
Ear Plugs	$4.49
	Total: $15.32

If you paid with a 20 dollar bill, how much change would you receive?

4)

Restaurant Supplies	
Spoons	$1.69
Forks	$2.46
Plates	$4.97
	Total: $9.12

If you paid with a 20 dollar bill, how much change would you receive?

5)

Malt Shop	
Hot Dog	$3.17
Burger	$3.49
Soda	$1.52
Shake	$4.95
	Total: $13.13

If you paid with a 20 dollar bill, how much change would you receive?

6)

Organic Fruits	
Apples	$2.27
Oranges	$4.25
Pears	$1.01
Cherries	$3.61
Peaches	$1.81
	Total: $12.95

If you paid with a 20 dollar bill, how much change would you receive?

Answers

1. **$7.24**
2. **$10.53**
3. **$4.68**
4. **$10.88**
5. **$6.87**
6. **$7.05**

1-6	83	67	50	33	17	0

Determining Change

Name:

Find the change for each receipt.

1)

Clothing Store	
Shoes	$2.91
Shirt	$4.52
Socks	$3.26
Hat	$4.16

If you paid with a 20 dollar bill, how much change would you receive?

2)

Lumber Store	
Nails	$3.83
Board	$2.19
Screws	$1.03
Pencils	$3.03

If you paid with a 20 dollar bill, how much change would you receive?

3)

Sports Store	
Baseball	$1.60
Baseball Cap	$2.42
Knee Pad	$2.44
Gloves	$2.88
Glasses	$3.19

If you paid with a 20 dollar bill, how much change would you receive?

4)

Movie Theater	
Popcorn	$1.61
Soda	$2.92
Candy	$1.24
Nachos	$4.88
Pickle	$1.42

If you paid with a 20 dollar bill, how much change would you receive?

5)

Candy Shop	
Lollipops	$2.99
Chocolate	$3.25
Gummies	$1.84

If you paid with a 20 dollar bill, how much change would you receive?

6)

Malt Shop	
Hot Dog	$1.33
Burger	$1.37
Soda	$2.54
Shake	$4.82
Malt	$4.37

If you paid with a 20 dollar bill, how much change would you receive?

Answers

1. _____
2. _____
3. _____
4. _____
5. _____
6. _____

1-6	83	67	50	33	17	0

Determining Change

Name: **Answer Key**

Find the change for each receipt.

1)

Clothing Store	
Shoes	$2.91
Shirt	$4.52
Socks	$3.26
Hat	$4.16
	Total: $14.85

If you paid with a 20 dollar bill, how much change would you receive?

2)

Lumber Store	
Nails	$3.83
Board	$2.19
Screws	$1.03
Pencils	$3.03
	Total: $10.08

If you paid with a 20 dollar bill, how much change would you receive?

3)

Sports Store	
Baseball	$1.60
Baseball Cap	$2.42
Knee Pad	$2.44
Gloves	$2.88
Glasses	$3.19
	Total: $12.53

If you paid with a 20 dollar bill, how much change would you receive?

4)

Movie Theater	
Popcorn	$1.61
Soda	$2.92
Candy	$1.24
Nachos	$4.88
Pickle	$1.42
	Total: $12.07

If you paid with a 20 dollar bill, how much change would you receive?

5)

Candy Shop	
Lollipops	$2.99
Chocolate	$3.25
Gummies	$1.84
	Total: $8.08

If you paid with a 20 dollar bill, how much change would you receive?

6)

Malt Shop	
Hot Dog	$1.33
Burger	$1.37
Soda	$2.54
Shake	$4.82
Malt	$4.37
	Total: $14.43

If you paid with a 20 dollar bill, how much change would you receive?

Answers

1. **$5.15**
2. **$9.92**
3. **$7.47**
4. **$7.93**
5. **$11.92**
6. **$5.57**

1-6	83	67	50	33	17	0

Determining Change

Name:

Find the change for each receipt.

1)

Malt Shop	
Hot Dog	$2.10
Burger	$3.45
Soda	$3.72
Shake	$1.90

If you paid with a 20 dollar bill, how much change would you receive?

2)

Candy Shop	
Lollipops	$3.97
Chocolate	$2.57
Gummies	$3.40
Caramel	$1.12
Hard Candy	$2.26

If you paid with a 20 dollar bill, how much change would you receive?

3)

John's Groceries	
Eggs	$4.14
Milk	$1.28
Cheese	$4.42
Bread	$1.32
Meat	$4.64

If you paid with a 20 dollar bill, how much change would you receive?

4)

Restaurant Supplies	
Spoons	$4.13
Forks	$2.60
Plates	$3.69

If you paid with a 20 dollar bill, how much change would you receive?

5)

Clothing Store	
Shoes	$3.55
Shirt	$1.14
Socks	$1.02
Hat	$3.56
Pants	$1.48

If you paid with a 20 dollar bill, how much change would you receive?

6)

Sports Store	
Baseball	$3.68
Baseball Cap	$3.17
Knee Pad	$2.82
Gloves	$3.02

If you paid with a 20 dollar bill, how much change would you receive?

Answers

1. _____
2. _____
3. _____
4. _____
5. _____
6. _____

1-6	83	67	50	33	17	0

Determining Change

Name: **Answer Key**

Find the change for each receipt.

1)

Malt Shop	
Hot Dog	$2.10
Burger	$3.45
Soda	$3.72
Shake	$1.90
	Total: $11.17

If you paid with a 20 dollar bill, how much change would you receive?

2)

Candy Shop	
Lollipops	$3.97
Chocolate	$2.57
Gummies	$3.40
Caramel	$1.12
Hard Candy	$2.26
	Total: $13.32

If you paid with a 20 dollar bill, how much change would you receive?

3)

John's Groceries	
Eggs	$4.14
Milk	$1.28
Cheese	$4.42
Bread	$1.32
Meat	$4.64
	Total: $15.80

If you paid with a 20 dollar bill, how much change would you receive?

4)

Restaurant Supplies	
Spoons	$4.13
Forks	$2.60
Plates	$3.69
	Total: $10.42

If you paid with a 20 dollar bill, how much change would you receive?

5)

Clothing Store	
Shoes	$3.55
Shirt	$1.14
Socks	$1.02
Hat	$3.56
Pants	$1.48
	Total: $10.75

If you paid with a 20 dollar bill, how much change would you receive?

6)

Sports Store	
Baseball	$3.68
Baseball Cap	$3.17
Knee Pad	$2.82
Gloves	$3.02
	Total: $12.69

If you paid with a 20 dollar bill, how much change would you receive?

Answers

1. **$8.83**
2. **$6.68**
3. **$4.20**
4. **$9.58**
5. **$9.25**
6. **$7.31**

1-6	83	67	50	33	17	0

Determining Change

Name:

Find the change for each receipt.

1)

Olivia's Office Supplies	
Box of pens	$3.26
Pack of pencils	$4.46
Paper	$1.03
Fasteners	$3.57

If you paid with a 20 dollar bill, how much change would you receive?

2)

Movie Theater	
Popcorn	$2.37
Soda	$1.11
Candy	$1.29

If you paid with a 20 dollar bill, how much change would you receive?

3)

Lumber Store	
Nails	$4.13
Board	$2.10
Screws	$1.98

If you paid with a 20 dollar bill, how much change would you receive?

4)

Clothing Store	
Shoes	$3.79
Shirt	$1.96
Socks	$2.48
Hat	$1.68

If you paid with a 20 dollar bill, how much change would you receive?

5)

Restaurant Supplies	
Spoons	$3.57
Forks	$1.52
Plates	$4.27

If you paid with a 20 dollar bill, how much change would you receive?

6)

Candy Shop	
Lollipops	$2.06
Chocolate	$2.62
Gummies	$2.23

If you paid with a 20 dollar bill, how much change would you receive?

Answers

1. _____
2. _____
3. _____
4. _____
5. _____
6. _____

1-6	83	67	50	33	17	0

Determining Change

Name: **Answer Key**

Find the change for each receipt.

1)

Olivia's Office Supplies	
Box of pens	$3.26
Pack of pencils	$4.46
Paper	$1.03
Fasteners	$3.57
	Total: $12.32

If you paid with a 20 dollar bill, how much change would you receive?

2)

Movie Theater	
Popcorn	$2.37
Soda	$1.11
Candy	$1.29
	Total: $4.77

If you paid with a 20 dollar bill, how much change would you receive?

3)

Lumber Store	
Nails	$4.13
Board	$2.10
Screws	$1.98
	Total: $8.21

If you paid with a 20 dollar bill, how much change would you receive?

4)

Clothing Store	
Shoes	$3.79
Shirt	$1.96
Socks	$2.48
Hat	$1.68
	Total: $9.91

If you paid with a 20 dollar bill, how much change would you receive?

5)

Restaurant Supplies	
Spoons	$3.57
Forks	$1.52
Plates	$4.27
	Total: $9.36

If you paid with a 20 dollar bill, how much change would you receive?

6)

Candy Shop	
Lollipops	$2.06
Chocolate	$2.62
Gummies	$2.23
	Total: $6.91

If you paid with a 20 dollar bill, how much change would you receive?

Answers

1. **$7.68**
2. **$15.23**
3. **$11.79**
4. **$10.09**
5. **$10.64**
6. **$13.09**

1-6	83	67	50	33	17	0